Name _____ Date _____

Cake Addition!

Directions: Solve the addition problems.

1. 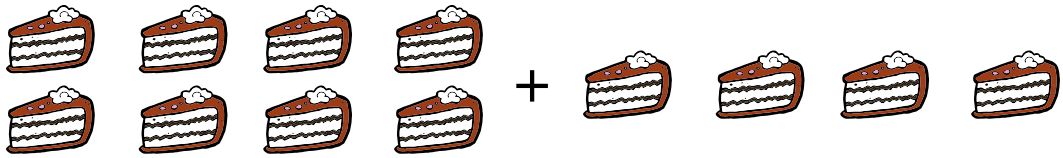 + =

2. 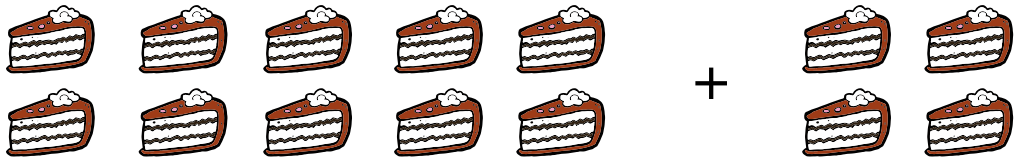 + =

3. 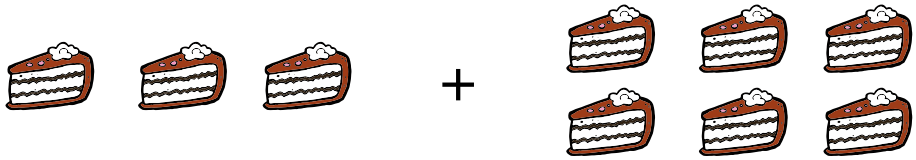 + =

4. 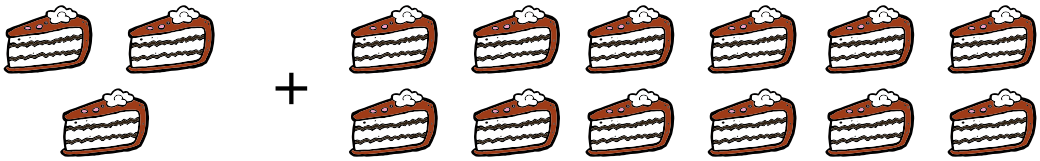 + =

5. 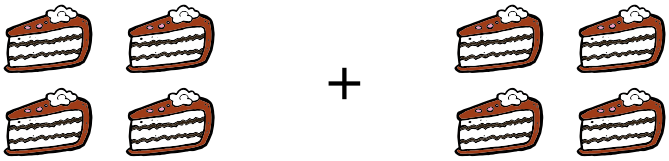 + =

6. 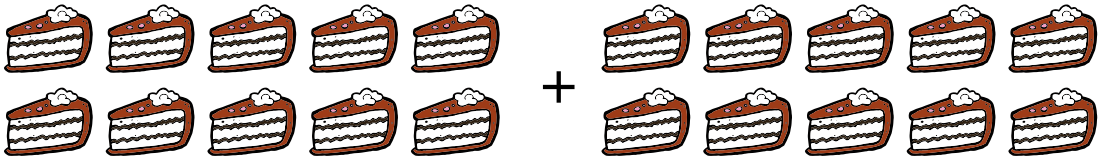 + =

7. 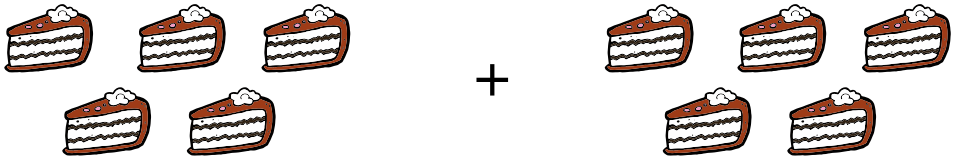 + =

8. 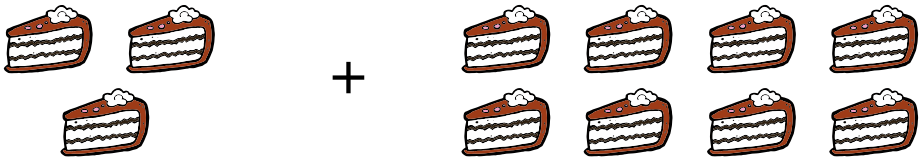 + =

www.timvandevall.com | Copyright © Dutch Renaissance Press LLC

Name _____ Date _____

Cake Addition! Answer Key

Directions: Solve the addition problems.

1. 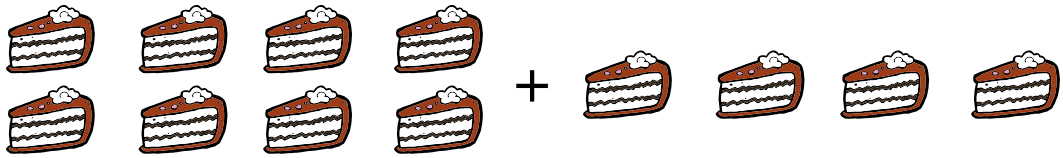 = 12

2. 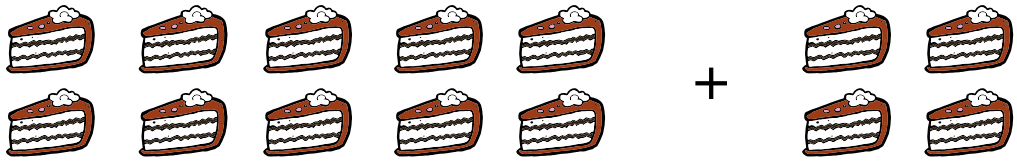 = 14

3. 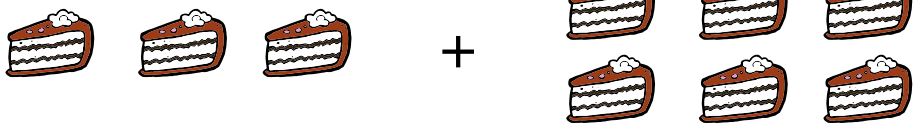 = 9

4. 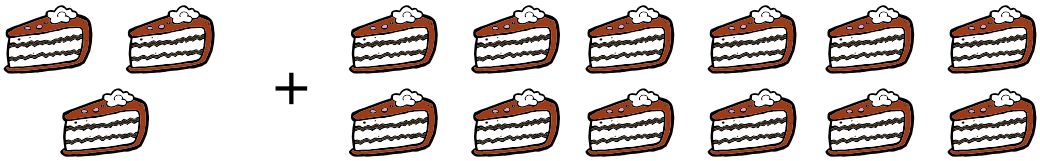 = 15

5. 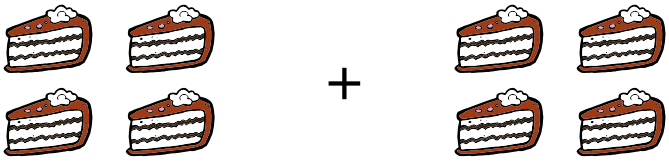 = 8

6. 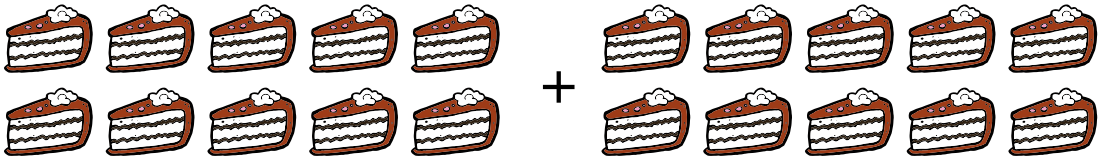 = 20

7. 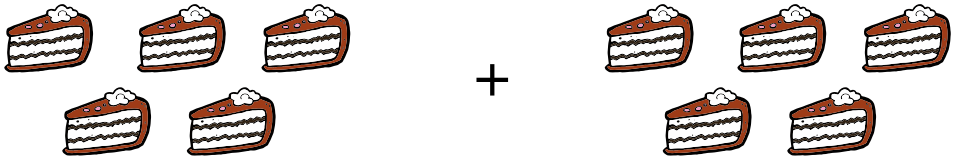 = 10

8. 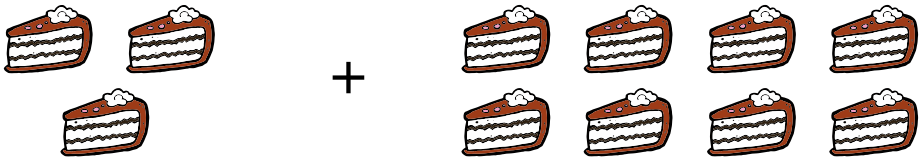 = 11

www.timvandevall.com | Copyright © Dutch Renaissance Press LLC